Maori Rafter Activity

Match each of the following rafter designs to the appropriate Frieze Group. Provide an explanation in each case.

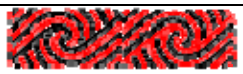
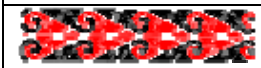
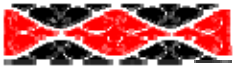
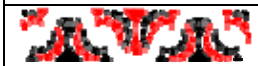
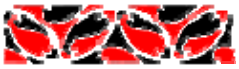
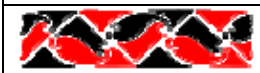

Which one of the 7 Frieze Groups is not represented above? Using the space below, create your own Maori Rafter design for this group.